1 덧셈과 뺄셈

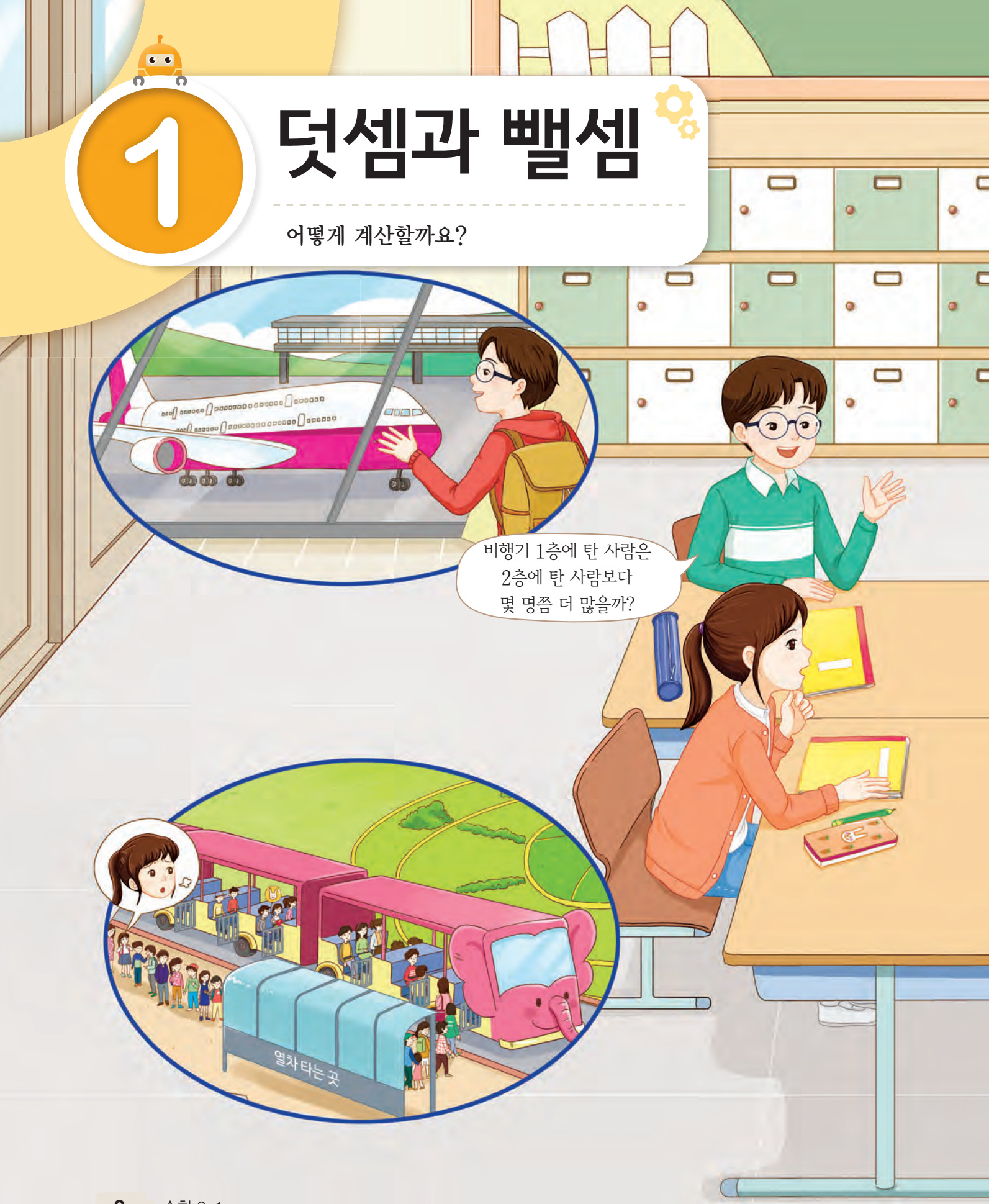

어떻게 계산할까요?

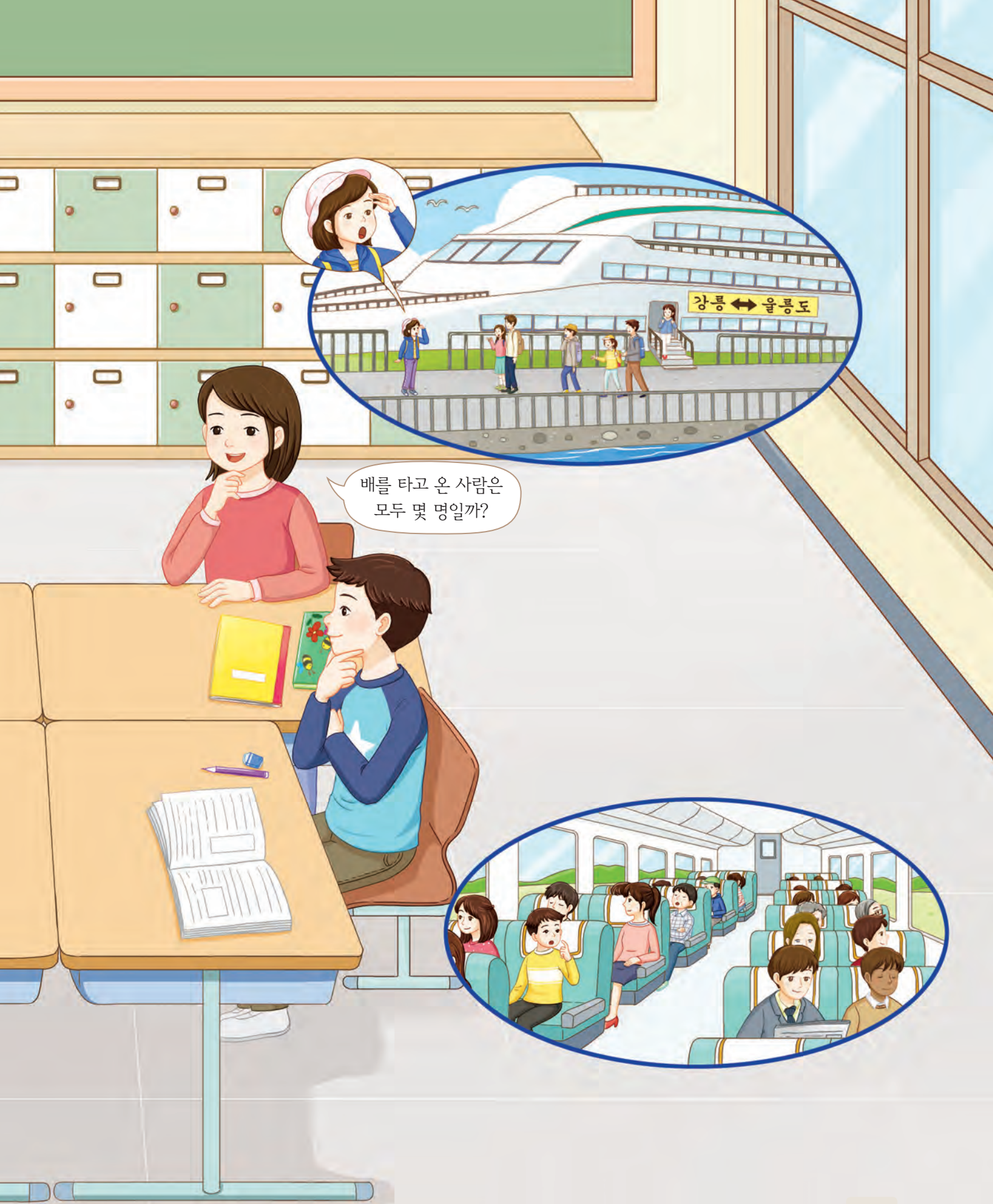
강릉 ↔ 울릉도
배를 타고 온 사람은
모두 몇 명일까?